Math 8
Mr. Toth

Classwork

Solving Systems of Equations by Graphing

Name: _____
Date: _____Per. _____

Solve the following systems by graphing.

1.

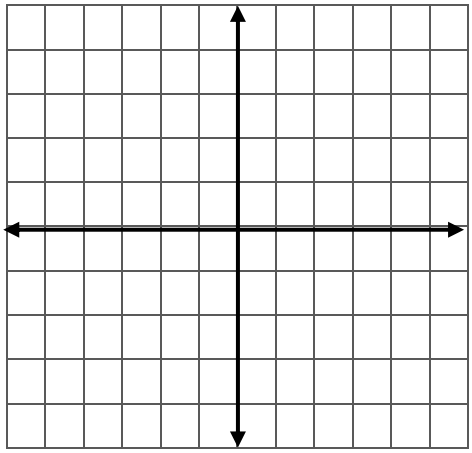

$y = 2x - 3$
   $y = -3x + 2$

2.

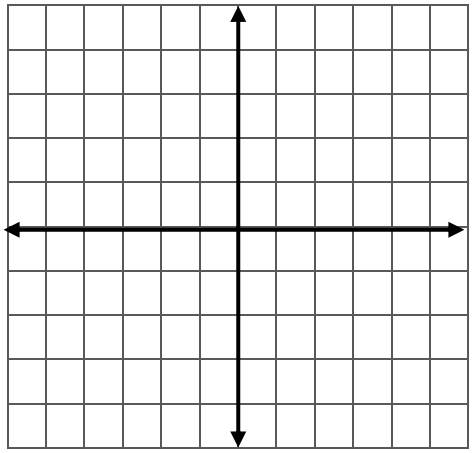

$y = -\frac{5}{3}x + 1$
   $y = -\frac{1}{3}x - 3$

3.

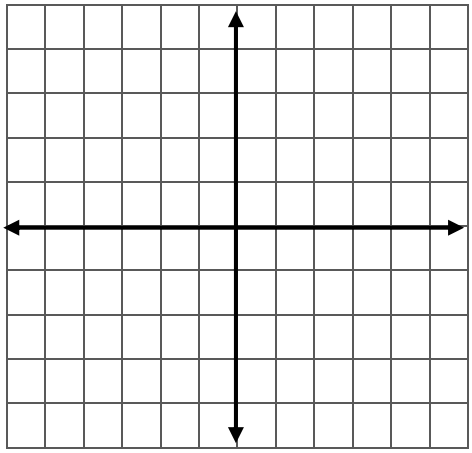

$y = -x + 1$
   $x = 3$

4.

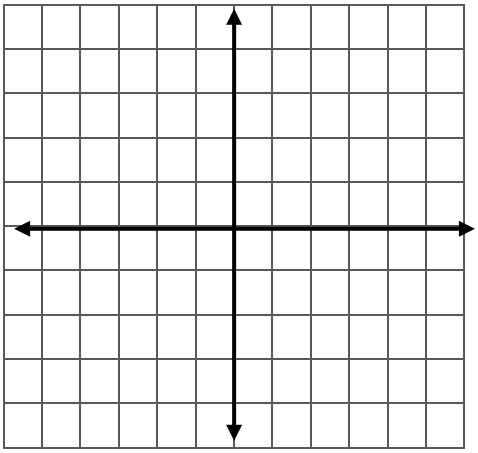

$y = 4x + 1$
   $y = x - 2$